Name : _____

# Surface Area - Solid Figures

Integers: ES1

Find the surface area of each solid figure.

1)

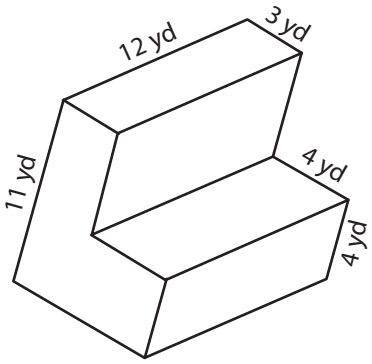


Surface Area = _____

2)

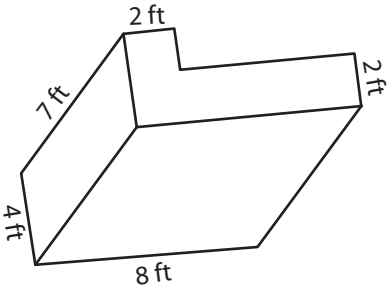


Surface Area = _____

3)

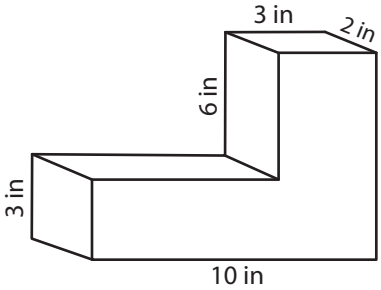


Surface Area = _____

4)

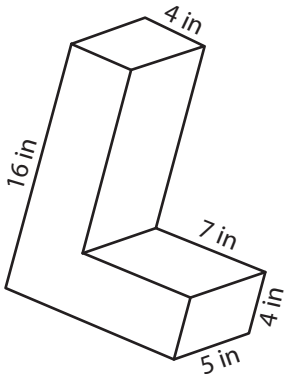


Surface Area = _____

5)

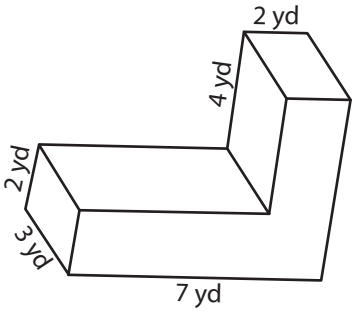


Surface Area = _____

6)

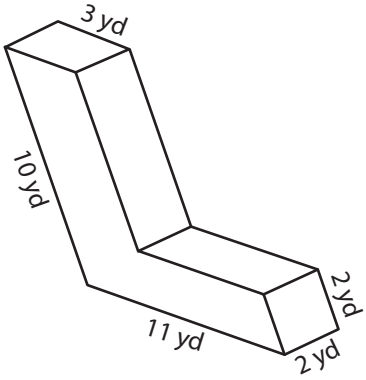


Surface Area = _____

7)

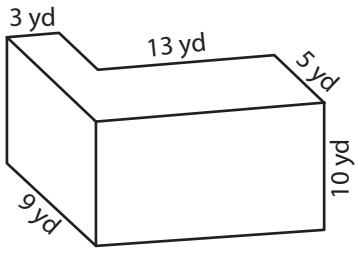


Surface Area = _____

8)

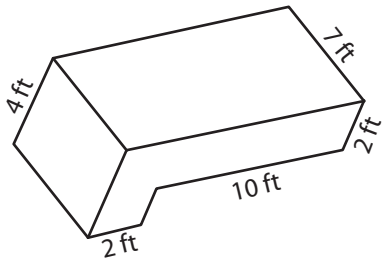


Surface Area = _____

9)

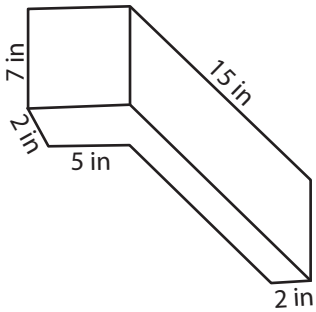


Surface Area = _____

Name : _____

**Answer key**

# Surface Area - Solid Figures

Integers: ES1

Find the surface area of each solid figure.

1)

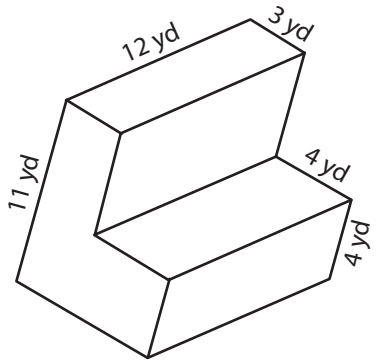


Surface Area = **530 yd²**

2)

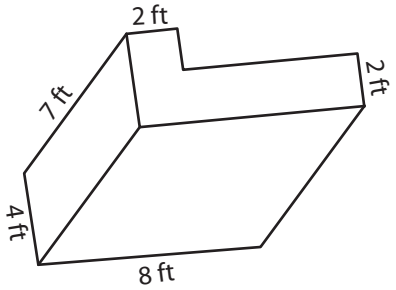


Surface Area = **208 ft²**

3)

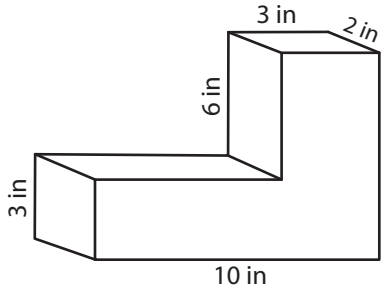


Surface Area = **172 in²**

4)

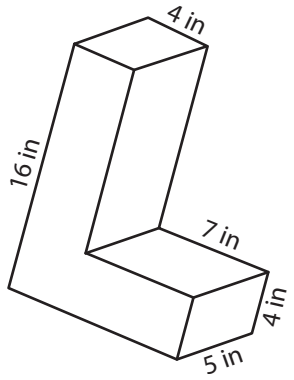


Surface Area = **454 in²**

5)

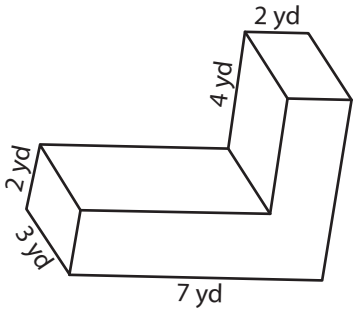


Surface Area = **122 yd²**

6)

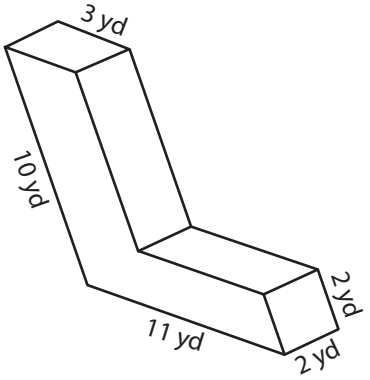


Surface Area = **176 yd²**

7)

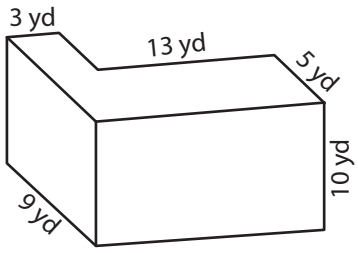


Surface Area = **684 yd²**

8)

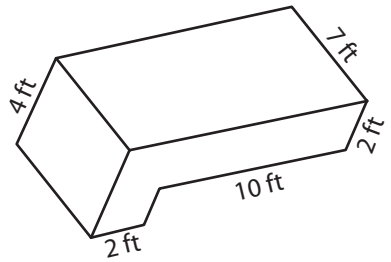


Surface Area = **280 ft²**

9)

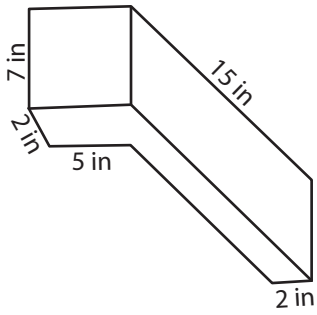


Surface Area = **388 in²**